OCR
RECOGNISING ACHIEVEMENT

OXFORD CAMBRIDGE AND RSA EXAMINATIONS

Advanced Subsidiary General Certificate of Education
Advanced General Certificate of Education

MEI STRUCTURED MATHEMATICS 4754(A)

Applications of Advanced Mathematics (C4)

Paper A

Monday **23 JANUARY 2006** Afternoon 1 hour 30 minutes

Additional materials:
8 page answer booklet
Graph paper
MEI Examination Formulae and Tables (MF2)

TIME 1 hour 30 minutes

INSTRUCTIONS TO CANDIDATES

- Write your name, centre number and candidate number in the spaces provided on the answer booklet.
- Answer **all** the questions.
- You are permitted to use a graphical calculator in this paper.
- Final answers should be given to a degree of accuracy appropriate to the context.

INFORMATION FOR CANDIDATES

- The number of marks is given in brackets [ ] at the end of each question or part question.
- You are advised that an answer may receive **no marks** unless you show sufficient detail of the working to indicate that a correct method is being used.
- The total number of marks for this paper is 72.

NOTE

- This paper will be followed by **Paper B: Comprehension.**

This question paper consists of 4 printed pages.

© OCR 2006 [T/102/2653] Registered Charity 1066969

Section A (36 marks)

1 Solve the equation $\dfrac{2x}{x-2} - \dfrac{4x}{x+1} = 3$. [5]

2 A curve is defined parametrically by the equations

$$x = t - \ln t, \qquad y = t + \ln t \qquad (t > 0).$$

Find the gradient of the curve at the point where $t = 2$. [5]

3 A triangle ABC has vertices $A(-2, 4, 1)$, $B(2, 3, 4)$ and $C(4, 8, 3)$. By calculating a suitable scalar product, show that angle ABC is a right angle. Hence calculate the area of the triangle. [6]

4 Solve the equation $2\sin 2\theta + \cos 2\theta = 1$, for $0° \leqslant \theta < 360°$. [6]

5 **(i)** Find the cartesian equation of the plane through the point $(2, -1, 4)$ with normal vector

$$\mathbf{n} = \begin{pmatrix} 1 \\ -1 \\ 2 \end{pmatrix}.$$ [3]

(ii) Find the coordinates of the point of intersection of this plane and the straight line with equation

$$\mathbf{r} = \begin{pmatrix} 7 \\ 12 \\ 9 \end{pmatrix} + \lambda \begin{pmatrix} 1 \\ 3 \\ 2 \end{pmatrix}.$$ [4]

6 **(i)** Find the first three non-zero terms of the binomial expansion of $\dfrac{1}{\sqrt{4-x^2}}$ for $|x| < 2$. [4]

(ii) Use this result to find an approximation for $\displaystyle\int_0^1 \frac{1}{\sqrt{4-x^2}}\,dx$, rounding your answer to 4 significant figures. [2]

(iii) Given that $\displaystyle\int \frac{1}{\sqrt{4-x^2}}\,dx = \arcsin\left(\tfrac{1}{2}x\right) + c$, evaluate $\displaystyle\int_0^1 \frac{1}{\sqrt{4-x^2}}\,dx$, rounding your answer to 4 significant figures. [1]

Section B (36 marks)

7

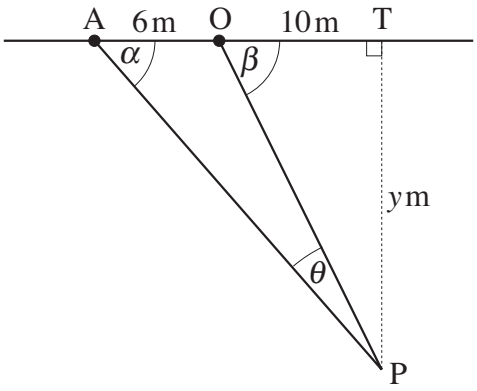

Fig. 7

In a game of rugby, a kick is to be taken from a point P (see Fig. 7). P is a perpendicular distance y metres from the line TOA. Other distances and angles are as shown.

(i) Show that $\theta = \beta - \alpha$, and hence that $\tan\theta = \dfrac{6y}{160 + y^2}$.

Calculate the angle θ when $y = 6$. [8]

(ii) By differentiating implicitly, show that $\dfrac{d\theta}{dy} = \dfrac{6(160 - y^2)}{(160 + y^2)^2}\cos^2\theta$. [5]

(iii) Use this result to find the value of y that maximises the angle θ. Calculate this maximum value of θ. [You need not verify that this value is indeed a maximum.] [4]

[Question 8 is printed overleaf.]

8 Some years ago an island was populated by red squirrels and there were no grey squirrels. Then grey squirrels were introduced.

The population x, in thousands, of red squirrels is modelled by the equation

$$x = \frac{a}{1 + kt},$$

where t is the time in years, and a and k are constants. When $t = 0$, $x = 2.5$.

(i) Show that $\frac{dx}{dt} = -\frac{kx^2}{a}$. [3]

(ii) Given that the initial population of 2.5 thousand red squirrels reduces to 1.6 thousand after one year, calculate a and k. [3]

(iii) What is the long-term population of red squirrels predicted by this model? [1]

The population y, in thousands, of grey squirrels is modelled by the differential equation

$$\frac{dy}{dt} = 2y - y^2.$$

When $t = 0$, $y = 1$.

(iv) Express $\frac{1}{2y - y^2}$ in partial fractions. [4]

(v) Hence show by integration that $\ln\left(\frac{y}{2-y}\right) = 2t$.

Show that $y = \frac{2}{1 + e^{-2t}}$. [7]

(vi) What is the long-term population of grey squirrels predicted by this model? [1]

Candidate Name	Centre Number	Candidate Number

OCR
RECOGNISING ACHIEVEMENT

OXFORD CAMBRIDGE AND RSA EXAMINATIONS

Advanced Subsidiary General Certificate of Education
Advanced General Certificate of Education

MEI STRUCTURED MATHEMATICS 4754(B)

Applications of Advanced Mathematics (C4)

Paper B: Comprehension

Monday **23 JANUARY 2006** Afternooon Up to 1 hour

Additional materials:
Rough paper
MEI Examination Formulae and Tables (MF2)

TIME Up to 1 hour

INSTRUCTIONS TO CANDIDATES

- Write your name, centre number and candidate number in the spaces at the top of this page.
- Answer **all** the questions.
- Write your answers in the spaces provided on the question paper.
- You are permitted to use a graphical calculator in this paper.
- Final answers should be given to a degree of accuracy appropriate to the context.

INFORMATION FOR CANDIDATES

- The number of marks is given in brackets [ ] at the end of each question or part question.
- The insert contains the text for use with the questions.
- You may find it helpful to make notes and do some calculations as you read the passage.
- You are **not** required to hand in these notes with your question paper.
- You are advised that an answer may receive **no marks** unless you show sufficient detail of the working to indicate that a correct method is being used.
- The total number of marks for this section is 18.

For Examiner's Use	
Qu.	Mark
1	
2	
3	
4	
5	
Total	

This question paper consists of 5 printed pages, 3 blank pages and an insert.

© OCR 2006 [T/102/2653] Registered Charity 1066969

For Examiner's Use

1 Line 59 says "Again Party G just misses out; if there had been 7 seats G would have got the last one."

Where is the evidence for this in the article? [1]

…….....……..

2 6 parties, P, Q, R, S, T and U take part in an election for 7 seats. Their results are shown in the table below.

Party	**Votes (%)**
P	30.2
Q	11.4
R	22.4
S	14.8
T	10.9
U	10.3

(i) Use the Trial-and-Improvement method, starting with values of 10% and 14%, to find an acceptance percentage for 7 seats, and state the allocation of the seats. [4]

Acceptance percentage, *a*%		**10%**	**14%**			
Party	**Votes (%)**	**Seats**	**Seats**	**Seats**	**Seats**	**Seats**
P	30.2					
Q	11.4					
R	22.4					
S	14.8					
T	10.9					
U	10.3					
Total seats						

Seat Allocation P …. Q …. R …. S …. T …. U ….

For Examiner's Use

(ii) Now apply the d'Hondt Formula to the same figures to find the allocation of the seats. [5]

	Round							
Party	**1**	**2**	**3**	**4**	**5**	**6**	**7**	**Residual**
P	30.2							
Q	11.4							
R	22.4							
S	14.8							
T	10.9							
U	10.3							
Seat allocated to								

Seat Allocation P .... Q .... R .... S .... T .... U ....

3 In this question, use the figures for the example used in Table 5 in the article, the notation described in the section "Equivalence of the two methods" and the value of 11 found for a in Table 4.

Treating Party E as Party 5, verify that $\dfrac{V_5}{N_5+1} < a \leqslant \dfrac{V_5}{N_5}$. [2]

.....

.....

.....

.....

.....

For Examiner's Use

4 Some of the intervals illustrated by the lines in the graph in Fig. 8 are given in this table.

Seats	Interval	Seats	Interval
1	$22.2 < a \leqslant 27.0$	5	
2	$16.6 < a \leqslant 22.2$	6	$10.6 < a \leqslant 11.1$
3		7	
4			

(i) Describe briefly, giving an example, the relationship between the end-points of these intervals and the values in Table 5, which is reproduced below. [2]

……

……

……

(ii) Complete the table *above*. [1]

	Round						
Party	**1**	**2**	**3**	**4**	**5**	**6**	**Residual**
A	22.2	22.2	11.1	11.1	11.1	11.1	7.4
B	6.1	6.1	6.1	6.1	6.1	6.1	6.1
C	27.0	13.5	13.5	13.5	9.0	9.0	9.0
D	16.6	16.6	16.6	8.3	8.3	8.3	8.3
E	11.2	11.2	11.2	11.2	11.2	5.6	5.6
F	3.7	3.7	3.7	3.7	3.7	3.7	3.7
G	10.6	10.6	10.6	10.6	10.6	10.6	10.6
H	2.6	2.6	2.6	2.6	2.6	2.6	2.6
Seat allocated to	**C**	**A**	**D**	**C**	**E**	**A**	

Table 5

For Examiner's Use

5 The ends of the vertical lines in Fig. 8 are marked with circles. Those at the tops of the lines are filled in, e.g. ●, whereas those at the bottom are not, e.g. ○.

(i) Relate this distinction to the use of inequality signs. [1]

.....

(ii) Show that the inequality on line 102 can be rearranged to give $0 \leqslant V_k - N_k a < a$. [1]

.....

.....

.....

.....

(iii) Hence justify the use of the inequality signs in line 102. [1]

.....

.....

.....

.....

OCR
RECOGNISING ACHIEVEMENT

OXFORD CAMBRIDGE AND RSA EXAMINATIONS

Advanced Subsidiary General Certificate of Education
Advanced General Certificate of Education

MEI STRUCTURED MATHEMATICS 4754(B)

Applications of Advanced Mathematics (C4)

Paper B: Comprehension

INSERT

Monday **23 JANUARY 2006** Afternoon Up to 1 hour

INSTRUCTIONS TO CANDIDATES

- This insert contains the text for use with the questions.

This insert consists of 8 printed pages.

© OCR 2006 [T/102/2653] Registered Charity 1066969

Electing Members of the European Parliament

The Regional List System

The British members of the European Parliament are elected using a form of proportional representation called the Regional List System. This article compares two different ways of working out who should be elected.

Great Britain is divided into 11 regions and each of these is assigned a number of seats in the European Parliament. So, for example, the South West region has 7 seats, meaning that it elects 7 members to the parliament.

Each political party in a region presents a list of candidates in order of preference. For example, in a region with 5 seats, Party A could present a list like that in Table 1.

	Party A
1	Comfort Owosu
2	Graham Reid
3	Simon White
4	Malini Ghosh
5	Sam Roy

Table 1

According to the proportion of the votes that Party A receives, 0, 1, 2, 3, 4 or all 5 of the people on the list may be elected.

Imagine an election for 6 seats in one region. It is contested by 8 political parties, A, B, C, D, E, F, G and H and the percentages of votes they receive are given in Table 2.

Party	**Votes (%)**
A	22.2
B	6.1
C	27.0
D	16.6
E	11.2
F	3.7
G	10.6
H	2.6

Table 2

How do you decide which parties get the 6 seats?

The Trial-and-Improvement method

The Regional List System is based on the idea that, in any particular regional election, a certain percentage of votes will win one seat. In this article, this is called the *acceptance percentage* and is denoted by $a\%$. A party which receives less than $a\%$ of the votes is given no seats; one that receives at least $a\%$ and less than $2a\%$ of the votes gets 1 seat; at least $2a\%$ and less than $3a\%$ of the votes translates into 2 seats and so on.

At first sight it might seem that, in the example in Table 2, since $100\% \div 6 = 16\frac{2}{3}\%$, the acceptance percentage should be about 16.7% of the votes. Clearly that will not work since it would give Parties A and C one seat each and none of the others would get any. Only 2 members would be elected rather than the required 6.

So what percentage of the votes is needed for exactly 6 people to be elected? One method of deciding is to try out different possible acceptance percentages and find one which results in 6 seats. In Table 3, values of a of 8, 10, 12 and 14 are tried out.

Acceptance percentage, $a\%$		**8%**	**10%**	**12%**	**14%**
Party	**Votes (%)**	**Seats**	**Seats**	**Seats**	**Seats**
A	22.2	2	2	1	1
B	6.1	0	0	0	0
C	27.0	3	2	2	1
D	16.6	2	1	1	1
E	11.2	1	1	0	0
F	3.7	0	0	0	0
G	10.6	1	1	0	0
H	2.6	0	0	0	0
Total seats		**9**	**7**	**4**	**3**

Table 3

Table 3 shows that an acceptance percentage of 10% is too low for 6 seats and one of 12% is too high. So it is natural to try 11%. This is shown in Table 4.

Party	Votes (%)	$a\% = 11\%$ Seats	Used Votes (%)	Unused Votes (%)
A	22.2	2	22	0.2
B	6.1	0	0	6.1
C	27.0	2	22	5.0
D	16.6	1	11	5.6
E	11.2	1	11	0.2
F	3.7	0	0	3.7
G	10.6	0	0	10.6
H	2.6	0	0	2.6
Total		**6**	**66.0%**	**34.0%**

Table 4

Table 4 shows that an acceptance percentage of 11% gives 2 seats each to Parties A and C and one each to D and E, making a total of 6 in all. Party G just misses out. Thus with these voting figures, and with 6 seats to be allocated, 11% is a suitable acceptance percentage.

This Trial-and-Improvement method involves finding an interval within which the acceptance percentage must lie, in this example between 10% and 12%, and then closing in on a suitable value. It is like solving an equation by a change of sign method, but with the difference that in this case there is a range of possible answers: in the example above any value greater than 10.6% up to and including 11.1% will give a satisfactory acceptance percentage.

The range of values that an acceptance percentage can take depends on the number of seats.

The d'Hondt Formula

A different method of allocation is provided by the d'Hondt Formula. This is illustrated in Table 5, using the same data as before.

	Round						
Party	**1**	**2**	**3**	**4**	**5**	**6**	**Residual**
A	22.2	22.2	11.1	11.1	11.1	11.1	7.4
B	6.1	6.1	6.1	6.1	6.1	6.1	6.1
C	27.0	13.5	13.5	13.5	9.0	9.0	9.0
D	16.6	16.6	16.6	8.3	8.3	8.3	8.3
E	11.2	11.2	11.2	11.2	11.2	5.6	5.6
F	3.7	3.7	3.7	3.7	3.7	3.7	3.7
G	10.6	10.6	10.6	10.6	10.6	10.6	10.6
H	2.6	2.6	2.6	2.6	2.6	2.6	2.6
Seat allocated to	**C**	**A**	**D**	**C**	**E**	**A**	

Table 5

The d'Hondt Formula provides an algorithm in which seats are allocated from the top down. Each time a party is allocated a seat its vote is replaced by $\frac{V}{n+1}$, where V is the percentage of votes it received originally and n is the number of seats it has now been allocated.

- In Round 1, Party C has the highest percentage, 27.0, so C gets the first seat.
- For Round 2, the vote for Party C is divided by $(n + 1)$, with n taking the value 1 since the party has now been allocated 1 seat. So the figure 27.0 for C is replaced by $27.0 \div 2 = 13.5$.
- The highest figure in Round 2 is 22.2 for Party A and so the next seat goes to A. The figure 22.2 for A is replaced by $22.2 \div 2 = 11.1$ in Round 3. The seat for Round 3 is allocated to Party D.
- In Round 4, Party C gets a second seat so that the value of n for this party is now 2. So the original figure for C is now divided by $(2 + 1) = 3$ for Round 5; $27.0 \div 3 = 9.0$.
- The figures in the final column, headed "Residual", are those that would be used if an extra seat were to be allocated. They do not have the same meaning as "Unused Votes" in Table 4.

In this example, the outcome obtained using the d'Hondt Formula is the same as that from the Trial-and-Improvement method, namely 2 seats each for A and C, and one each for D and E. Again Party G just misses out; if there had been 7 seats G would have got the last one.

Equivalence of the two methods

Since the two methods are completely different, it comes as something of a surprise that in this example they produce the same outcome. The question then arises as to whether they will always produce the same outcome.

The results of the real elections are worked out using the d'Hondt Formula; if there were circumstances in which this produced different outcomes from the Trial-and-Improvement method, there might be doubt about the fairness of the election.

It is, however, possible to show that the outcomes from the two methods will always be the same.

Before seeing how to do this, it is important to understand that there are fundamental differences between the methods.

- The Trial-and-Improvement method is based on finding an acceptance percentage for the particular number of seats; for a different number of seats you have to find a different acceptance percentage.
- Using the d'Hondt Formula, an acceptance percentage is never known. The method gives the outcome round by round for as many seats as are to be allocated.

In the Trial-and-Improvement method, call the parties Party 1, Party 2, … , Party m.

Suppose that Party k receives $V_k\%$ of the votes and is allocated N_k seats.

One way of looking at this outcome is that each of the N_k elected members of parliament received an acceptance percentage of the votes, $a\%$, and then there were some "unused votes" left over, as shown in Table 4.

The percentage of unused votes must be less than the acceptance percentage; otherwise the party would have been allocated another seat.

Therefore $$V_k - (N_k \times a) < a$$

and so $$a > \frac{V_k}{N_k + 1}.$$

This is true for all the values of k from 1 to m.

A second condition arises for those parties that have been allocated seats. If such a party had been allocated one fewer seat, $N_k - 1$ instead of N_k, the percentage of votes left over would have been at least the acceptance percentage.

Therefore $$V_k - (N_k - 1)a \geqslant a$$

and so $$a \leqslant \frac{V_k}{N_k}.$$

(If, however, a party has not been allocated any seats anyway, then there is no equivalent second inequality.)

Thus $$\frac{V_k}{N_k + 1} < a \leqslant \frac{V_k}{N_k} \qquad \text{if } N_k > 0$$

and $$\frac{V_k}{N_k + 1} < a \qquad \text{if } N_k = 0.$$

Now look at Table 6 below. This reproduces row C from Table 5 illustrating the d'Hondt Formula.

	Round						
Party	**1**	**2**	**3**	**4**	**5**	**6**	**Residual**
C	27.0	13.5	13.5	13.5	9.0	9.0	9.0
Seat allocated to	**C**			**C**			

Table 6

Using the notation above, with C as Party 3, this becomes Table 7.

	Round						
Party	**1**	**2**	**3**	**4**	**5**	**6**	**Residual**
C	V_3	$\frac{1}{2}V_3$	$\frac{1}{2}V_3$	$\frac{1}{2}V_3$	$\frac{1}{3}V_3$	$\frac{1}{3}V_3$	$\frac{1}{3}V_3$
Seat allocated to	**C**			**C**			

Table 7

So in this case the acceptance percentage lies between $\frac{1}{2}V_3$, which gives another seat in Round 4, and $\frac{1}{3}V_3$ which does not give another seat.

So $$\tfrac{1}{3}V_3 < a \leqslant \tfrac{1}{2}V_3.$$

This result can be generalised by replacing Party 3 by Party k, and the 2 seats by N_k seats, to obtain the result found above for the Trial-and-Improvement method,

$$\frac{V_k}{N_k + 1} < a \leqslant \frac{V_k}{N_k}.$$

Thus the two methods are indeed equivalent.

Discovering the d'Hondt Formula

While the Trial-and-Improvement method is straightforward, the d'Hondt Formula is quite subtle, so much so that it is natural to ask "How did anyone think this up in the first place?"

The method owes its name to Victor d'Hondt, a Belgian lawyer and mathematician who first described it in 1878. It is used in many countries, including the United States where it is called the Jefferson Method.

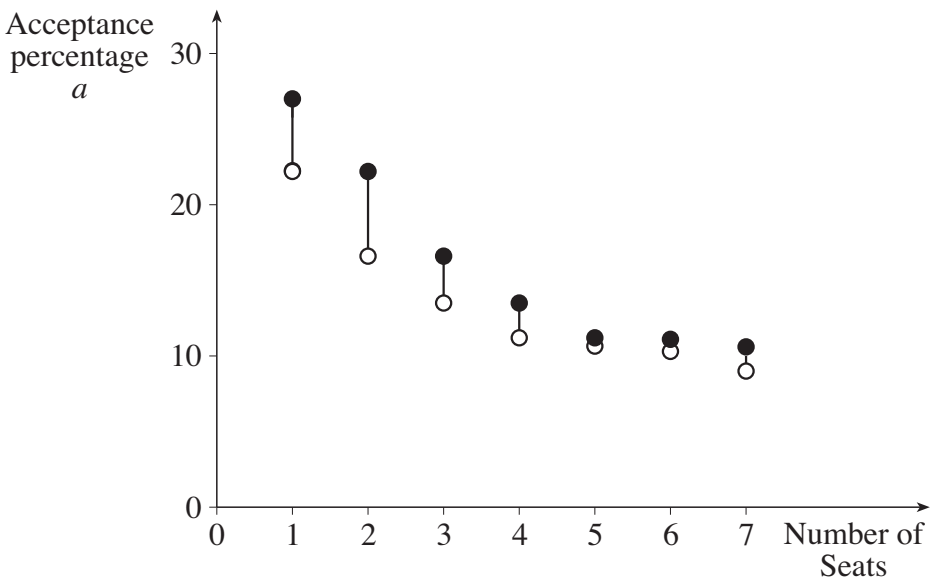

Fig. 8

Which is the better method?

The graph in Fig. 8 provides a clue as to how it might have been discovered. Fig. 8 shows the ranges of possible acceptance percentages for different numbers of seats, for the figures in Table 2. To draw such a graph, you need to work out the end-points of the various ranges. The range $10.6 < a \leqslant 11.1$ for the case of electing 6 people was given on line 37. These end-points turn out to be the largest numbers in successive Rounds in Table 5 which illustrates the d'Hondt Formula. Thus drawing this type of graph leads you into the d'Hondt Formula.

Since the two methods are equivalent, there is no mathematical reason to declare either to be the better.

There are, however, two other considerations.

- Is one method easier than the other to apply? 120
- Is one method easier than the other for the public to understand, and so more likely to generate confidence in the outcome?